Exercice :

Ecris les fractions en chiffres puis en lettres, comme l'exemple :

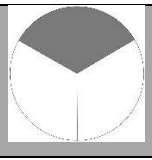	$\frac{1}{3}$	un tiers
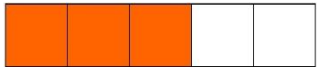		
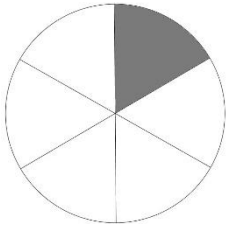		
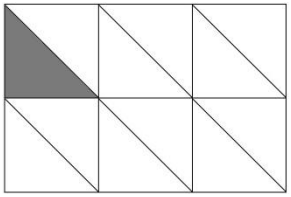		
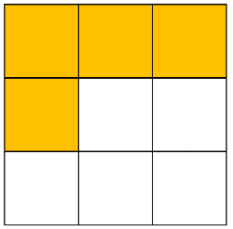		

Exercice :

Ecris les fractions en chiffres puis en lettres, comme l'exemple :

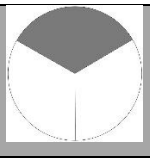	$\frac{1}{3}$	un tiers
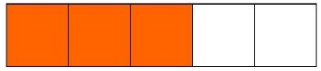		
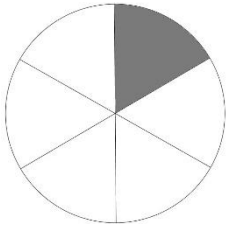		
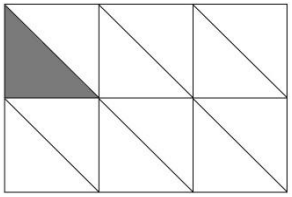		